THE VILLAGE
INTERNATIONAL SCHOOL
"We Nurture Dreams"

GRADE: I Date: 08 -08-2023	REVIEW 1 (2023-24) MATHS	Marks:10 Time: 30 minutes

Name:

Class & Section:

Q.No.	Questions	Mark
1	Tick the picture which is different. 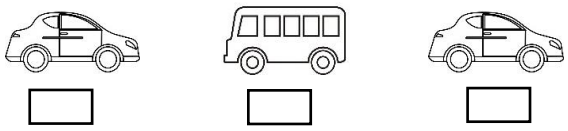	
2	Identify and colour the shape. **Square** → 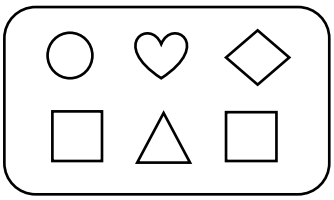	
3	Write what number comes just before: **3**	
4	Circle the flower at the bottom. 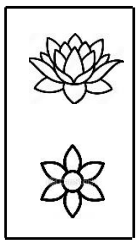	
5	Tick what comes next. 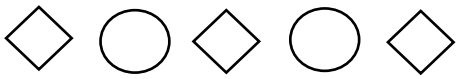 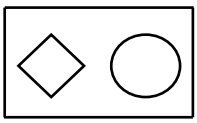	

6	Colour the house that is near the tree. 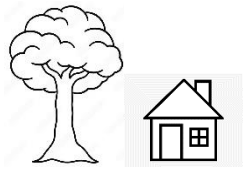 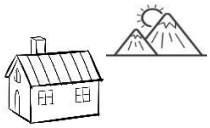	
7	Colour the objects that will slide. 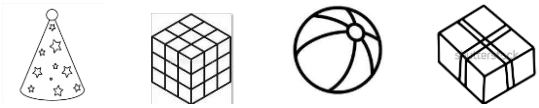	
8	Draw a ball inside the jar. 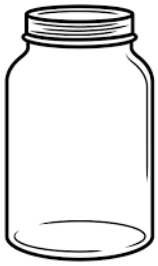	
9	Look at the picture and fill in the blanks. 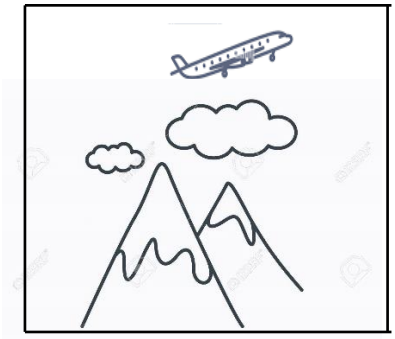 a) The aeroplane is flying …….. the clouds (below, above)	
10	Circle the part that belongs to the picture. 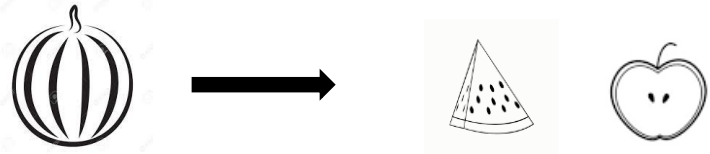	